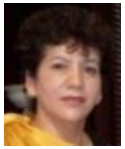

Area of a Triangle

Work out the area of the following triangles. They are not drawn to scale.
Be sure to include units in your answer.

①

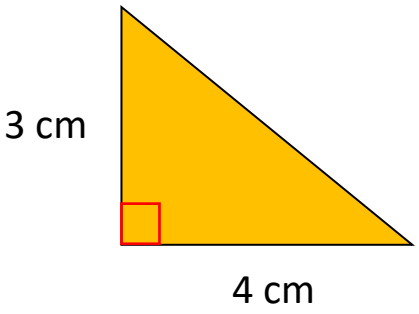

②

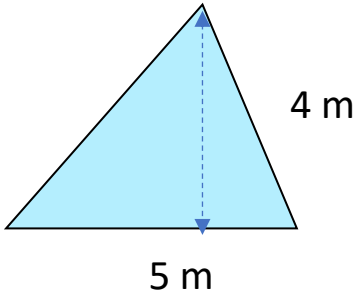

③

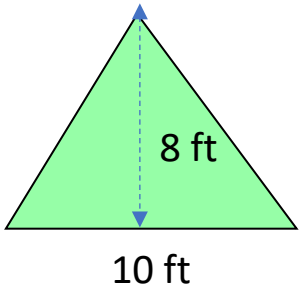

④

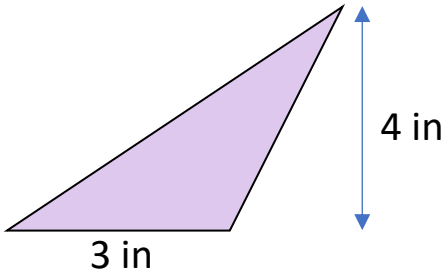

⑤

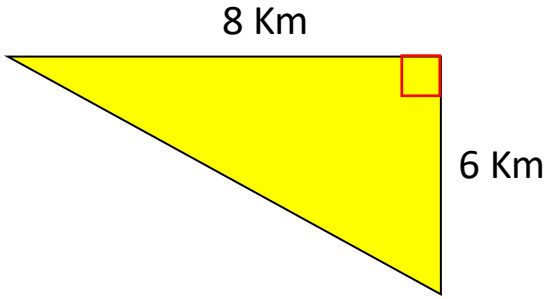

⑥

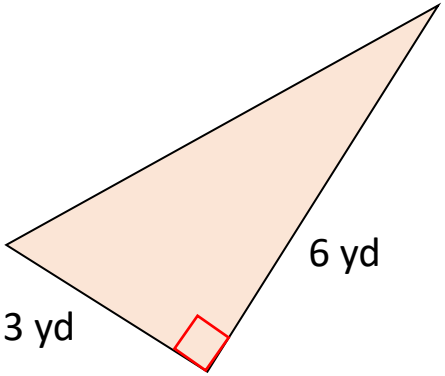